



How many toppings are on the pizza?




$$\text{mushroom} \square + \text{tomato slice} \square = \square$$

How many toppings are on the pizza?



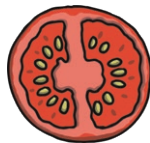

$$\text{tomato slice} \quad \square + \text{pepperoni slice} \quad \square = \square$$

How many toppings are on the pizza?




$$\text{mushroom} \square + \text{bell pepper} \square = \square$$

How many toppings are on the pizza?





+

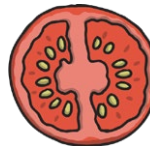


=

How many toppings are on the pizza?



+



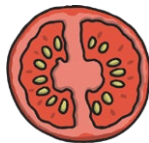

=

How many
toppings are
on the pizza?



$$\text{Green pepper slice} \quad \square + \text{Tomato slice} \quad \square = \square$$

How many
toppings are
on the pizza?





+



=

How many toppings are on the pizza?




+




=

How many toppings are on the pizza?



$$\text{mushroom} \quad \square + \text{tomato} \quad \square = \square$$

How many toppings are on the pizza?



$$\text{pepperoni} \square + \text{bell pepper} \square = \square$$